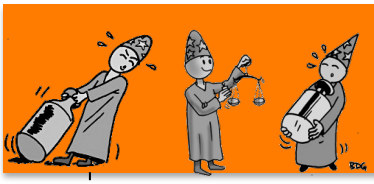

Mesures

Fiche 4

Les masses

1 Je colorie la bonne réponse.

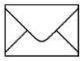 g kg	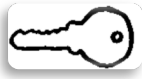 g kg	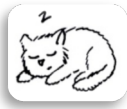 g kg
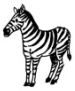 g kg	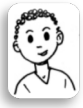 g kg	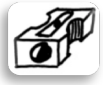 g kg

2 Je calcule la masse de chaque objet.

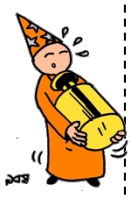

_____ g

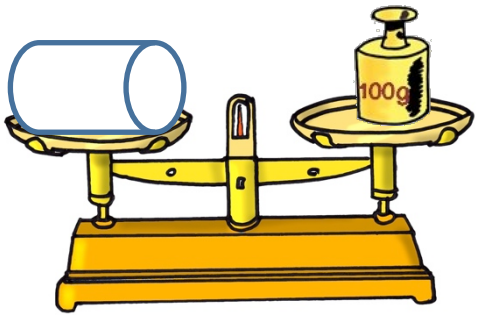

_____ g

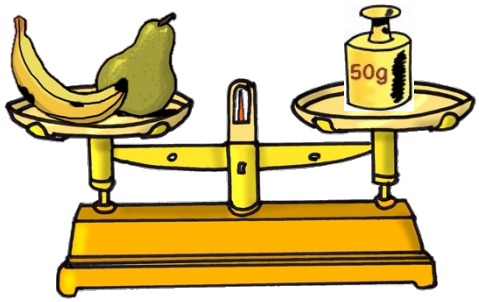

_____ g

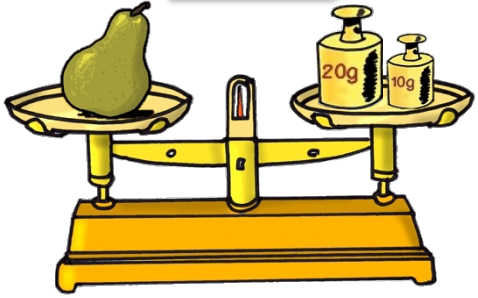

_____ g

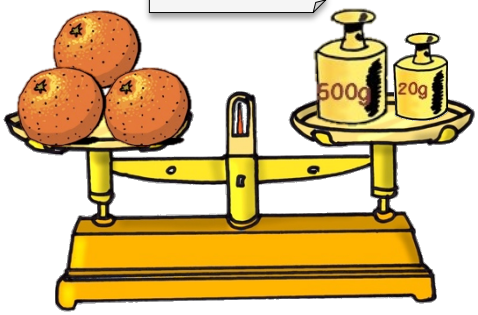

_____ g

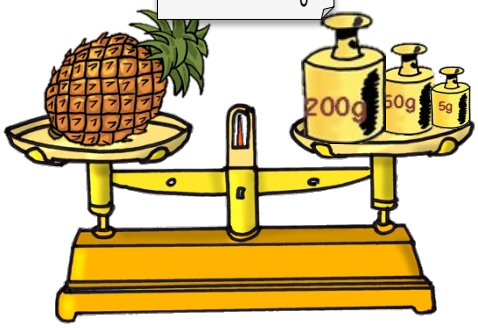

_____ g

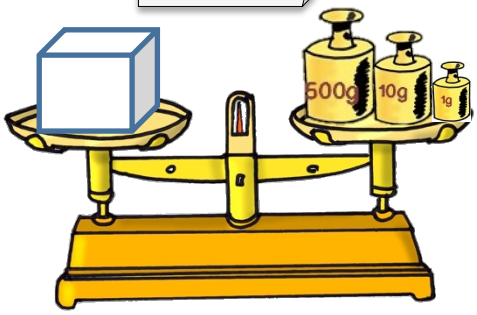